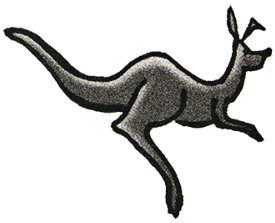

Rozwiąż działanie matematyczne i pokoloruj właściwą ilość kółek.

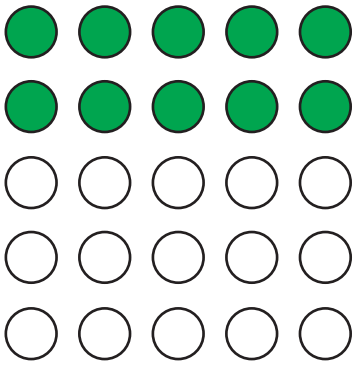

9+1

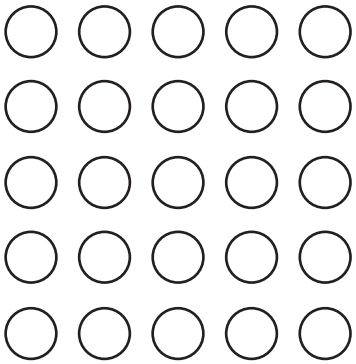

11+3

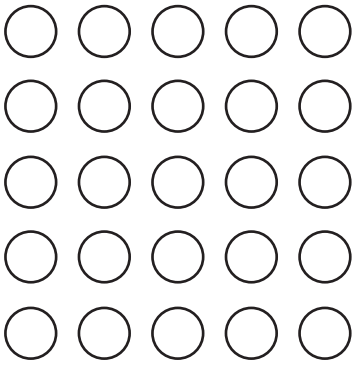

5+5

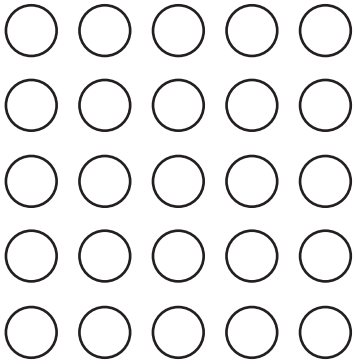

12+6

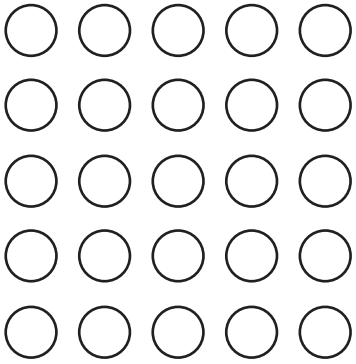

3+2

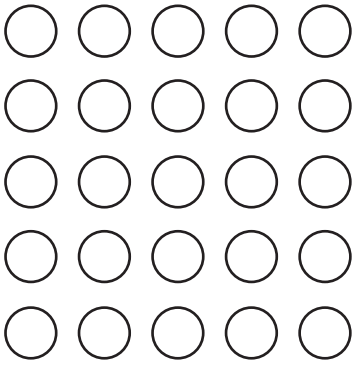

8+7

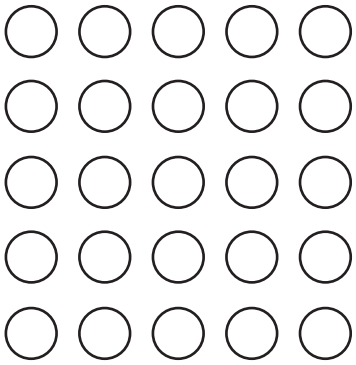

13+4

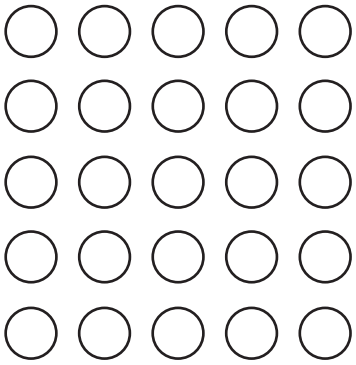

6+5

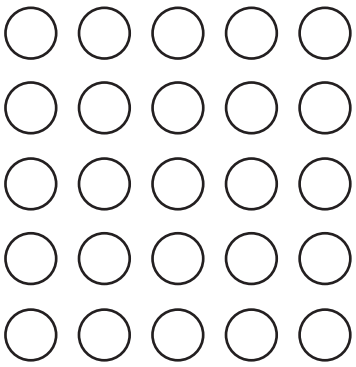

20+5

Illustrations©Jim Tsinganos